Translink

Eco-Schools

KS1 English

Place the following words in alphabetical order:

Write the answers in the spaces provided.

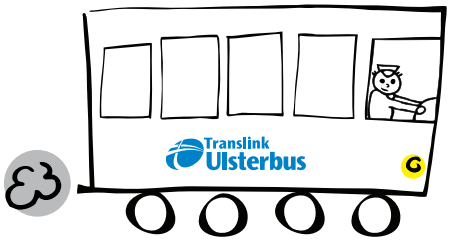

Bus

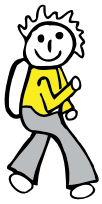

Walk

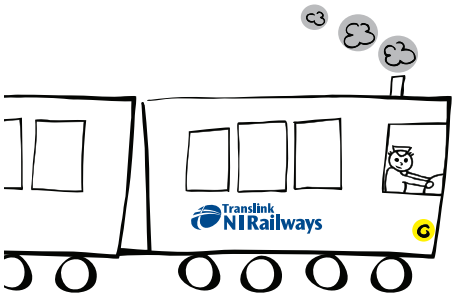

Train

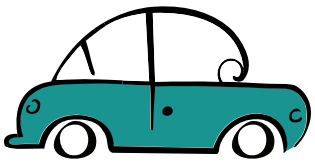

Car

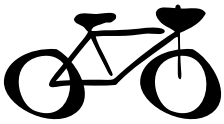

Cycle

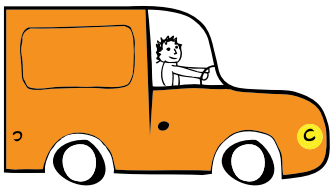

Van

1. .....
2. .....
3. .....
4. .....
5. .....
6. .....

Translink Eco-Schools Travel Challenge

Translink

Eco-Schools

KS1 English

Match the rhyming words by drawing a line to connect them from dot to dot.

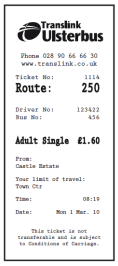

Ticket •

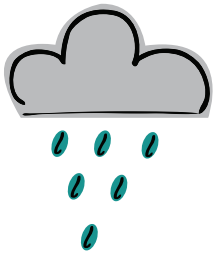

• **Rain**

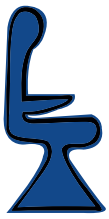

Seat •

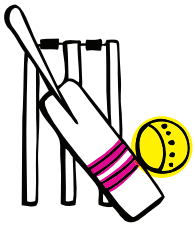

• **Cricket**

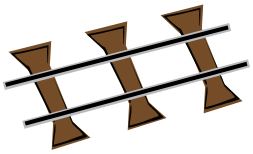

Track •

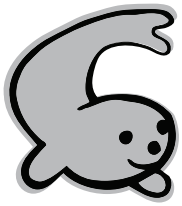

• **Seal**

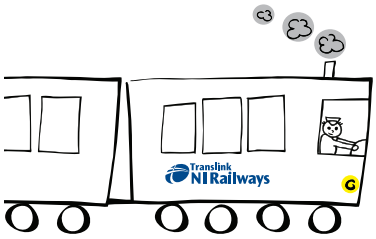

Train •

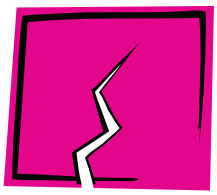

• **Crack**

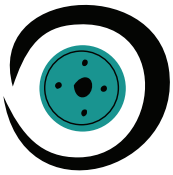

Wheel •

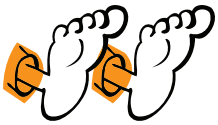

• **Feet**

Translink Eco-Schools Travel Challenge

Translink

Eco-Schools

KS1 English

Match the correct job to each passenger.

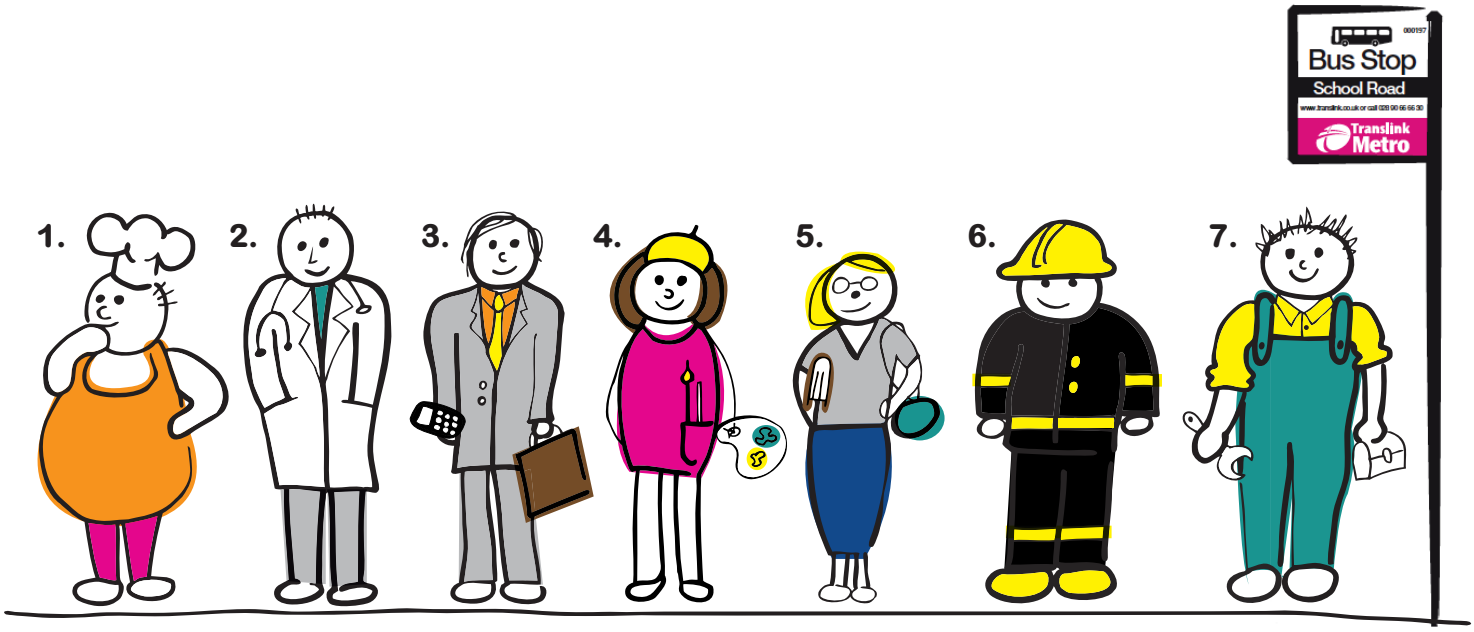

Doctor

Write your answer in the spaces provided.

Mechanic
Teacher
Artist
Baker
Fireman
Businessman

1. .....
2. .....
3. .....
4. .....
5. .....
6. .....
7. .....

Translink Eco-Schools Travel Challenge

Translink

Eco-Schools

KS1 English

Look at the questions below and circle the correct answer from the lists provided.

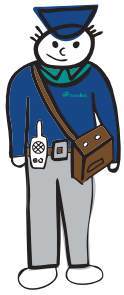

- **Where can you safely climb aboard a bus?**

  traffic lights / zebra crossing / bus stop / car park

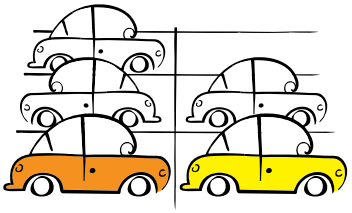

- **Who can you buy your train ticket from?**

  butcher / teacher / train conductor / doctor / bus driver

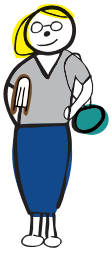

- **What is important to wear while cycling to keep you safe?**

  helmet / apron / goggles / gloves / shorts

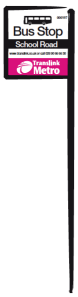

- **Where can you find out what time the train or bus arrives at?**

  cinema / comic book / timetable / newspaper / bank

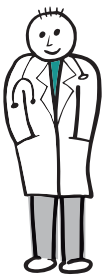

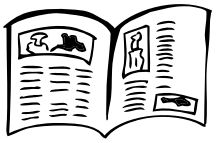

Translink Eco-Schools Travel Challenge

Translink

Eco-Schools

KS1 English

Circle all the things that you might see at the train station?

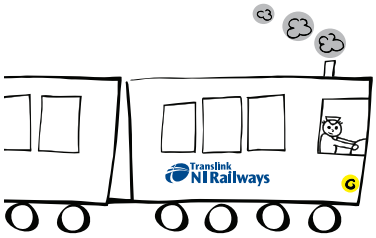

Train

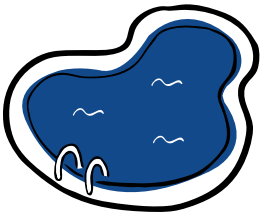

Swimming pool

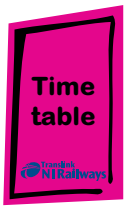

Timetables

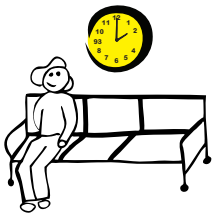

Waiting area

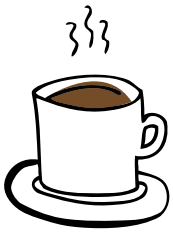

Café

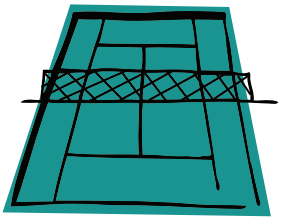

Tennis court

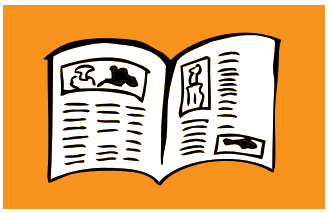

Newsagents

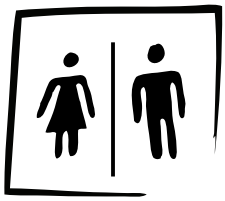

Toilets

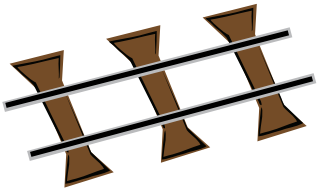

Railway track

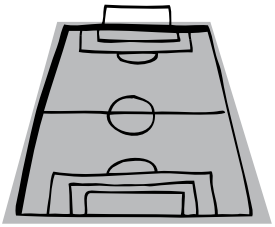

Football pitch

Translink
Eco-Schools
Travel
Challenge

Translink

Eco-Schools

KS1 English

Sarah and her mum are going to travel by bus. They go to the bus station ticket desk to buy their tickets for the journey.

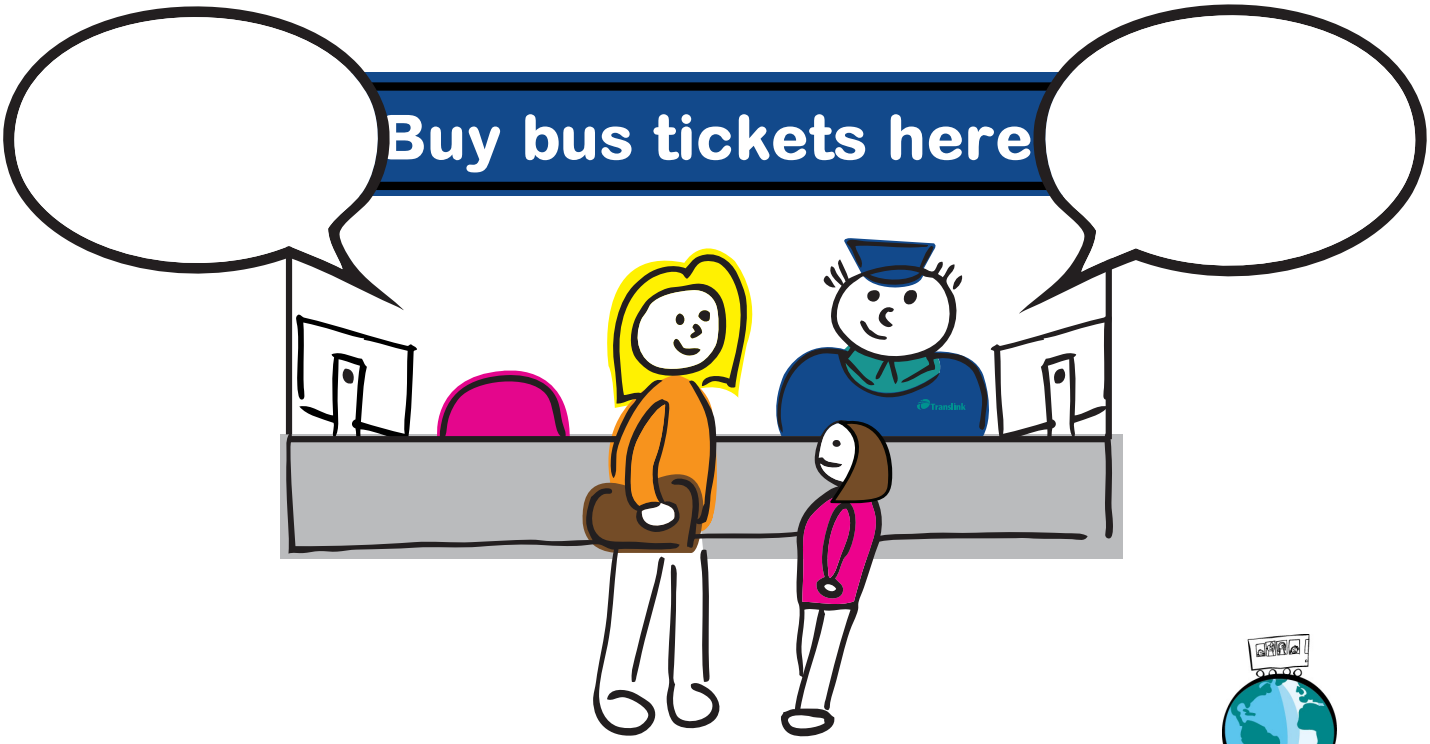

1. Write what you think Sarah's mum would ask the ticket seller in the speech bubble.
2. Write what you think the ticket seller would say to Sarah's mum.

Consider

- Where Sarah wants to travel to?
- What time Sarah wants to travel at?
- How many people are travelling?
- Are the people travelling adults, children or both?
- How much might a bus ticket cost?
- Will Sarah and her mum make just one single journey or a return journey?

Translink Eco-Schools Travel Challenge

Translink

Eco-Schools

KS1 English

Look at the 2 pictures of the train ticket conductor. He checks and sells tickets to passengers onboard the train.

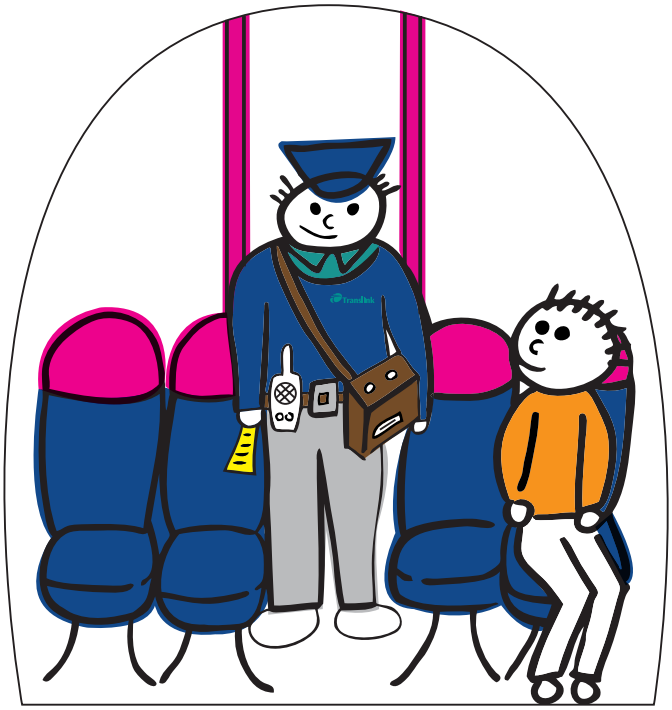

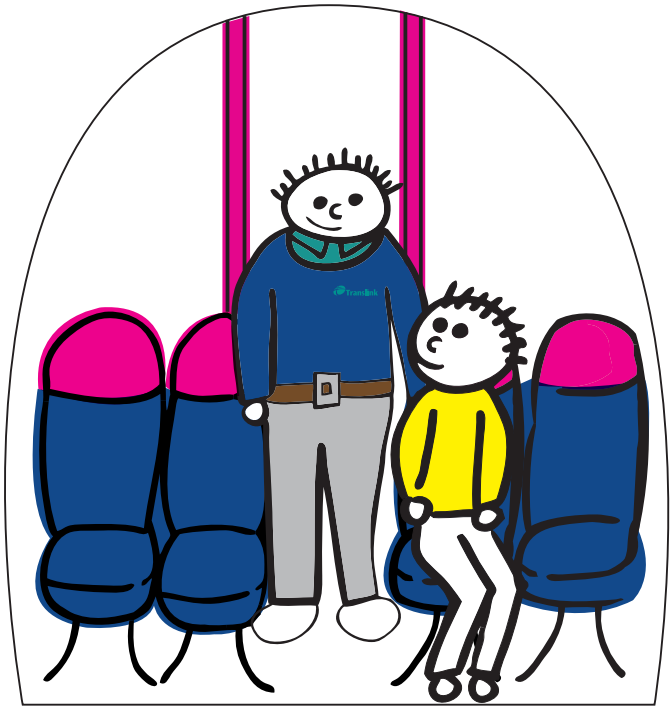

Can you spot any differences between the 2 pictures?

List the differences you spot.

1. .....

2. .....

3. .....

4. .....

5. .....

6. .....

Translink Eco-Schools Travel Challenge

Translink

Eco-Schools

KS1 Maths

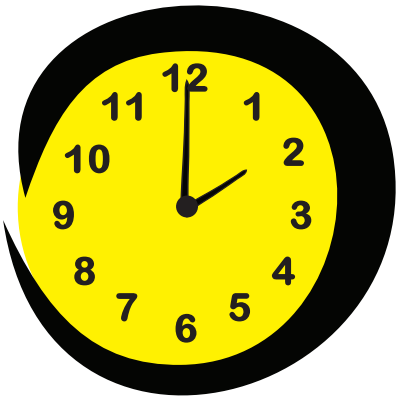

Central Station Timetable

Destination	Bangor	Lisburn	Larne	Portadown	Newry
Train A Departure Time	2.30pm	3.00pm	4.00pm	4.30pm	5.30pm
Train B Departure Time	3.00pm	3.30pm	4.30pm	5.30pm	6.00pm

- **Look at the station clock. What time is it?**

  .....

- **Look at the station timetable. How long will passengers need to wait before Train B will travel to Lisburn?**

  .....

- **How long will passengers need to wait for Train A to Larne?**

  .....

- **What is the latest departure time to travel to Portadown?**

  .....

- **If passengers miss the 2.30pm departure to Bangor how long will they have to wait before the next train to Bangor leaves?**

  .....

Translink Eco-Schools Travel Challenge